Meaning of multiplication

Grade 2 Multiplication Worksheet

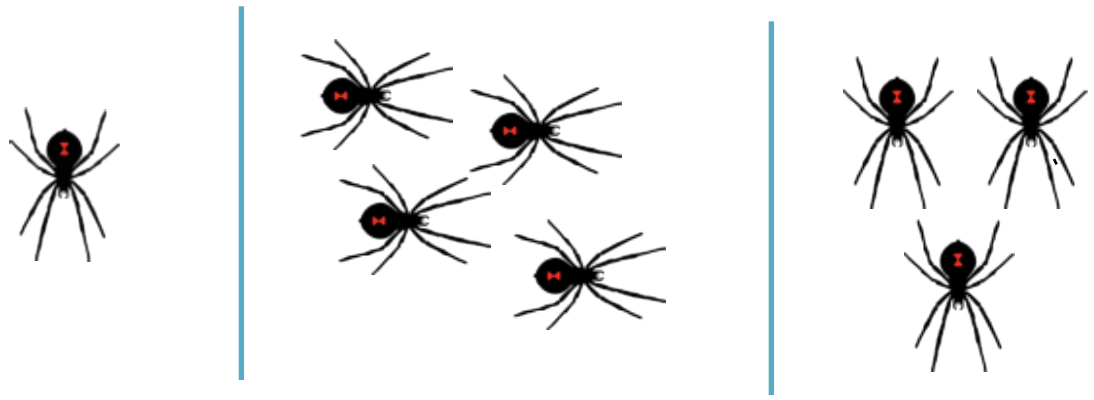

Circle the group of objects that match the equation:

$$3 \times 8 = 24$$

How many spider legs are in that group? ___

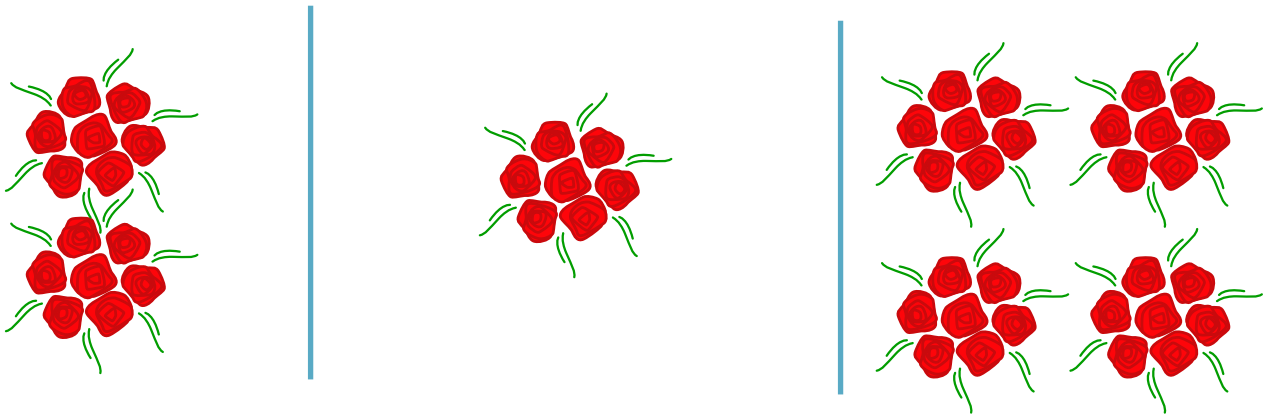

$$4 \times 7 = 28$$

How many roses are in that group? ___

Meaning of multiplication

Grade 2 Multiplication Worksheet

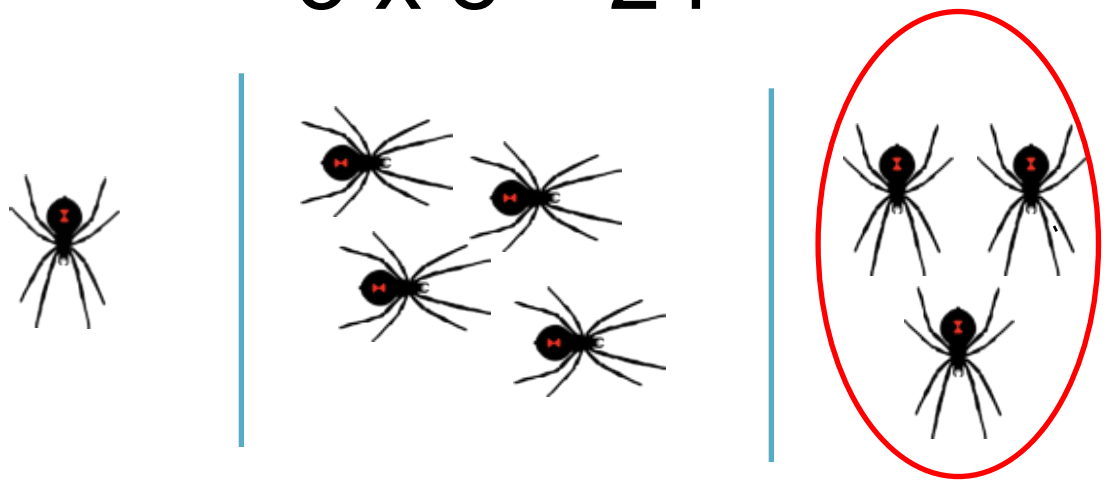

Circle the group of objects that match the equation:

$$3 \times 8 = 24$$

How many spider legs are in that group? 24

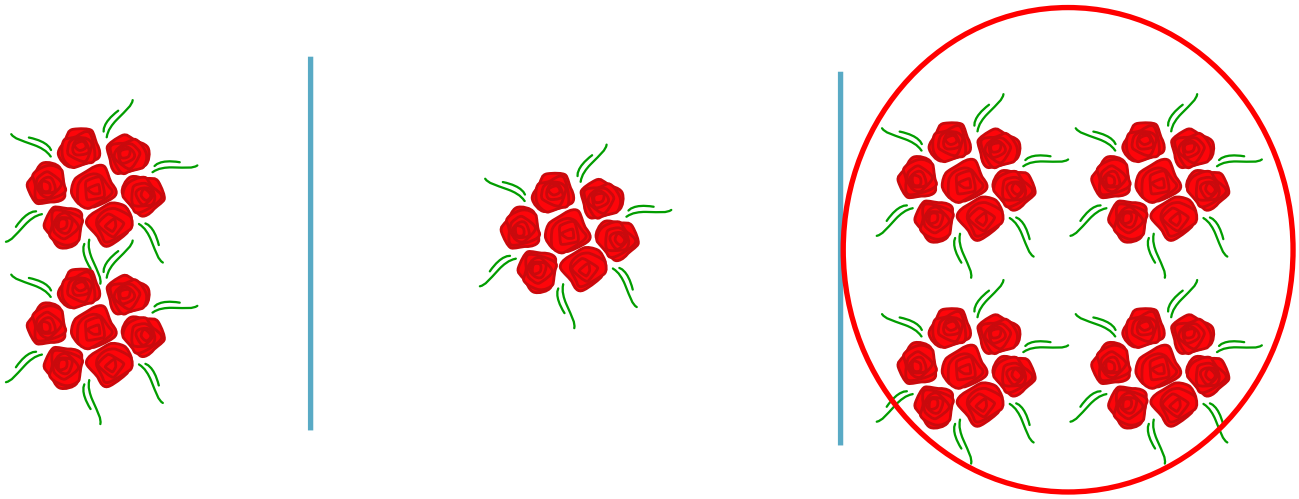

$$4 \times 7 = 28$$

How many roses are in that group? 28